1

A) VELG RIKTIGE ORD (trekk linjer):

(det kan være flere ord til en figur, og flere figurer til et ord)

FIRKANT

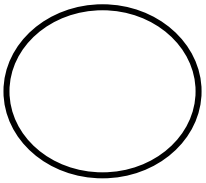

TREKANT

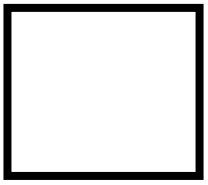

SIRKEL

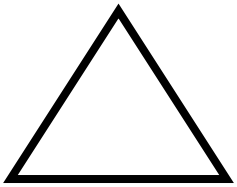

KVADRAT

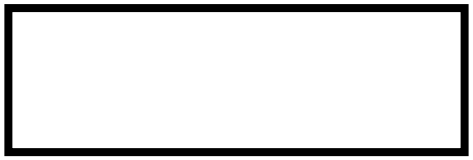

TRIANGEL

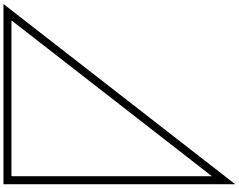

REKTANGEL

B) VELG RIKTIGE ORD (trekk linjer):

(det kan være flere ord til I en figur, og flere figurer til et ord)

FIRKANT

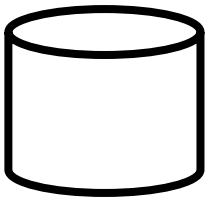

FEMKANT

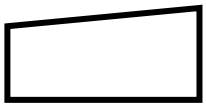

SEKSKANT

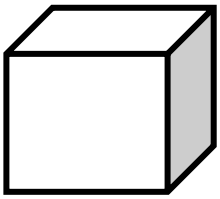

KVADRAT

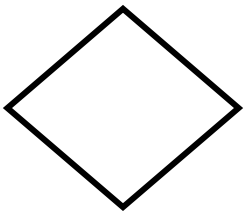

TERNING

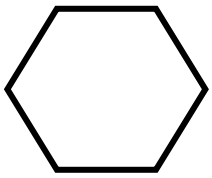

SYLINDER

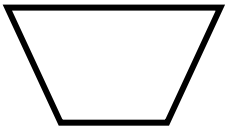

BOKS

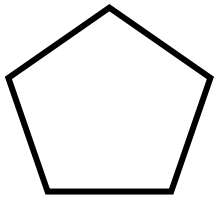

KASSE

2

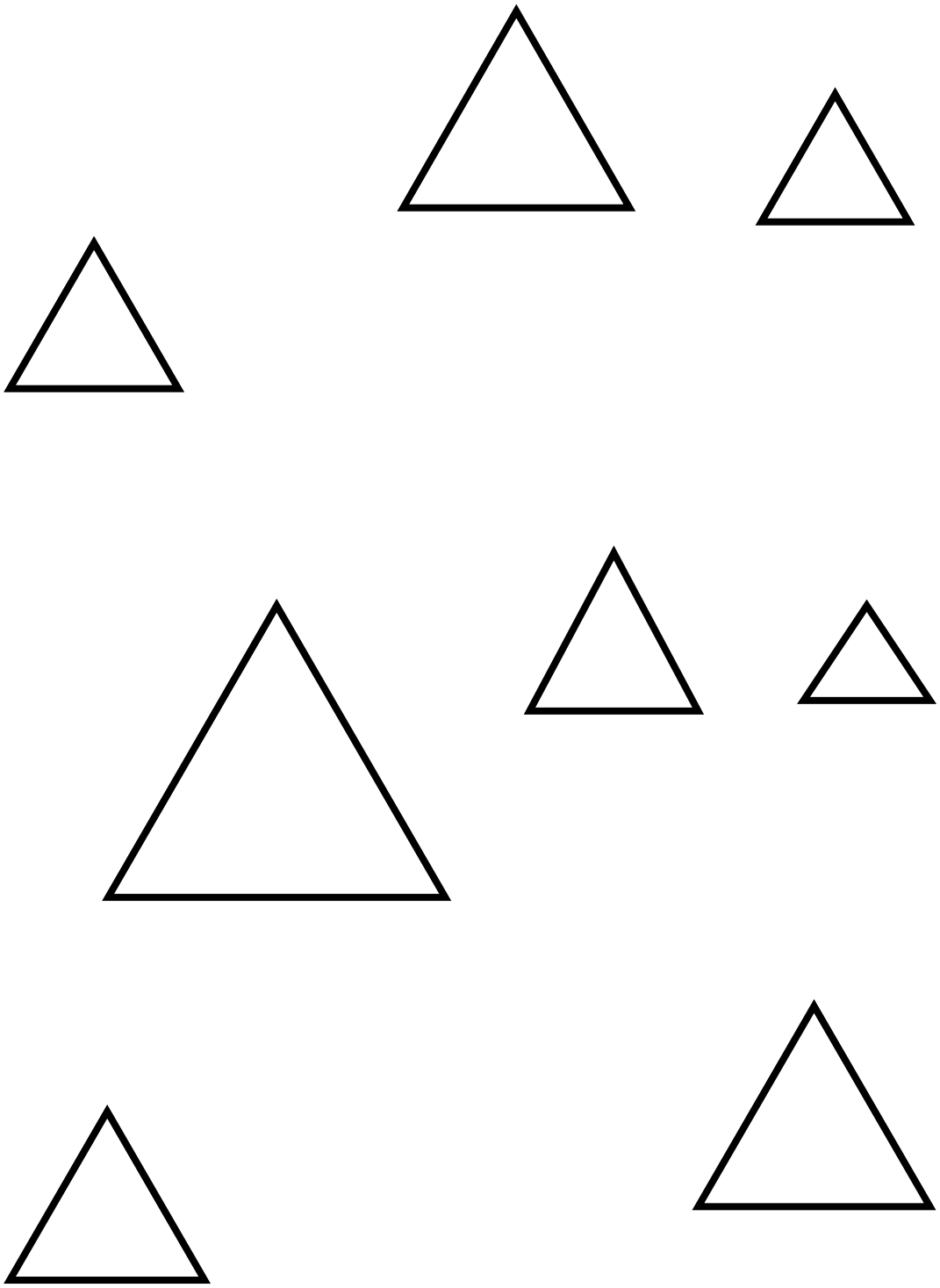

A) FINN DEN **STØRSTE** TREKANTEN

B) FINN DEN **MINSTE** TREKANTEN

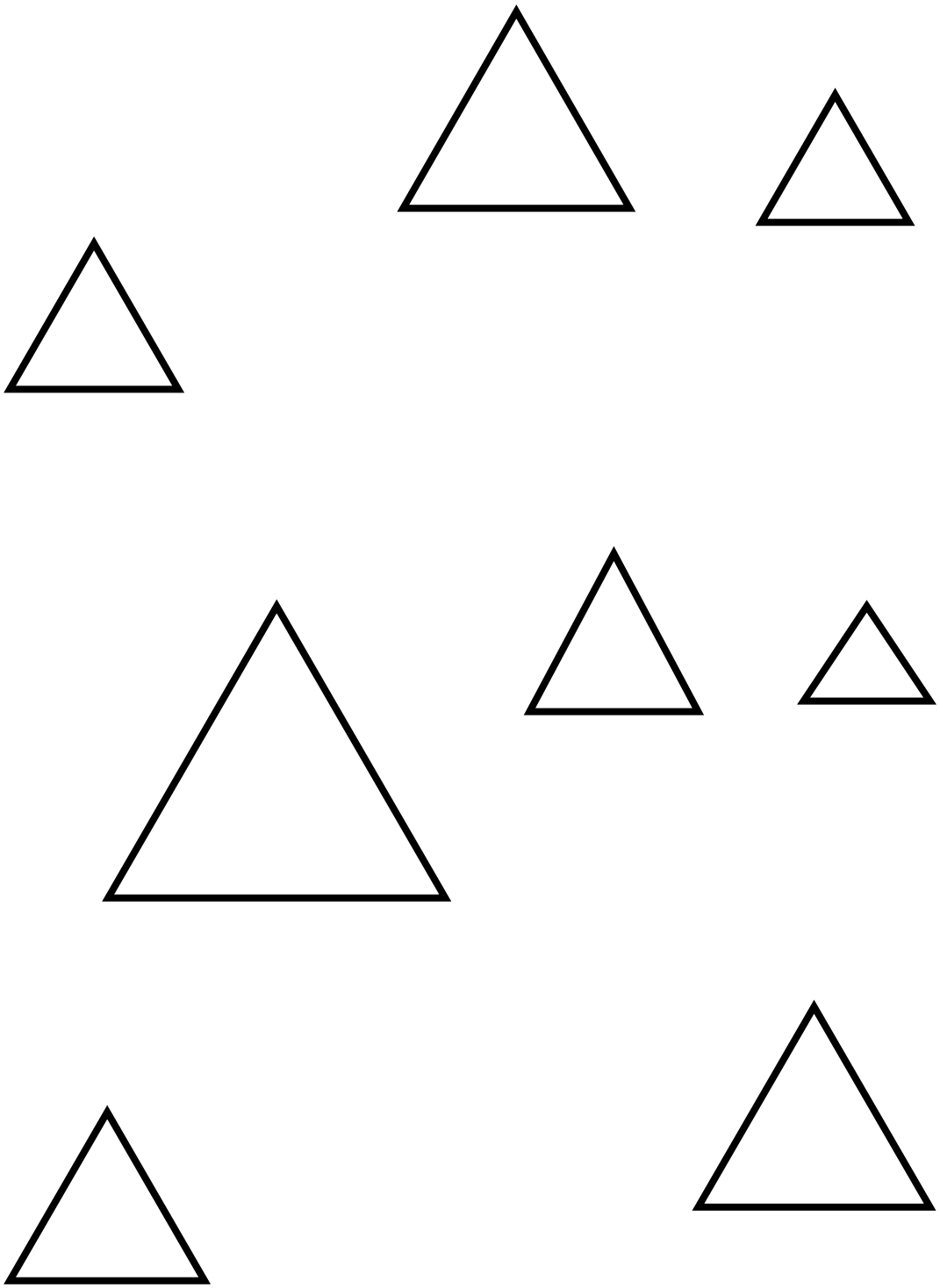

C) FINN DEN SOM ER **<u>ØVERST</u>** på arket

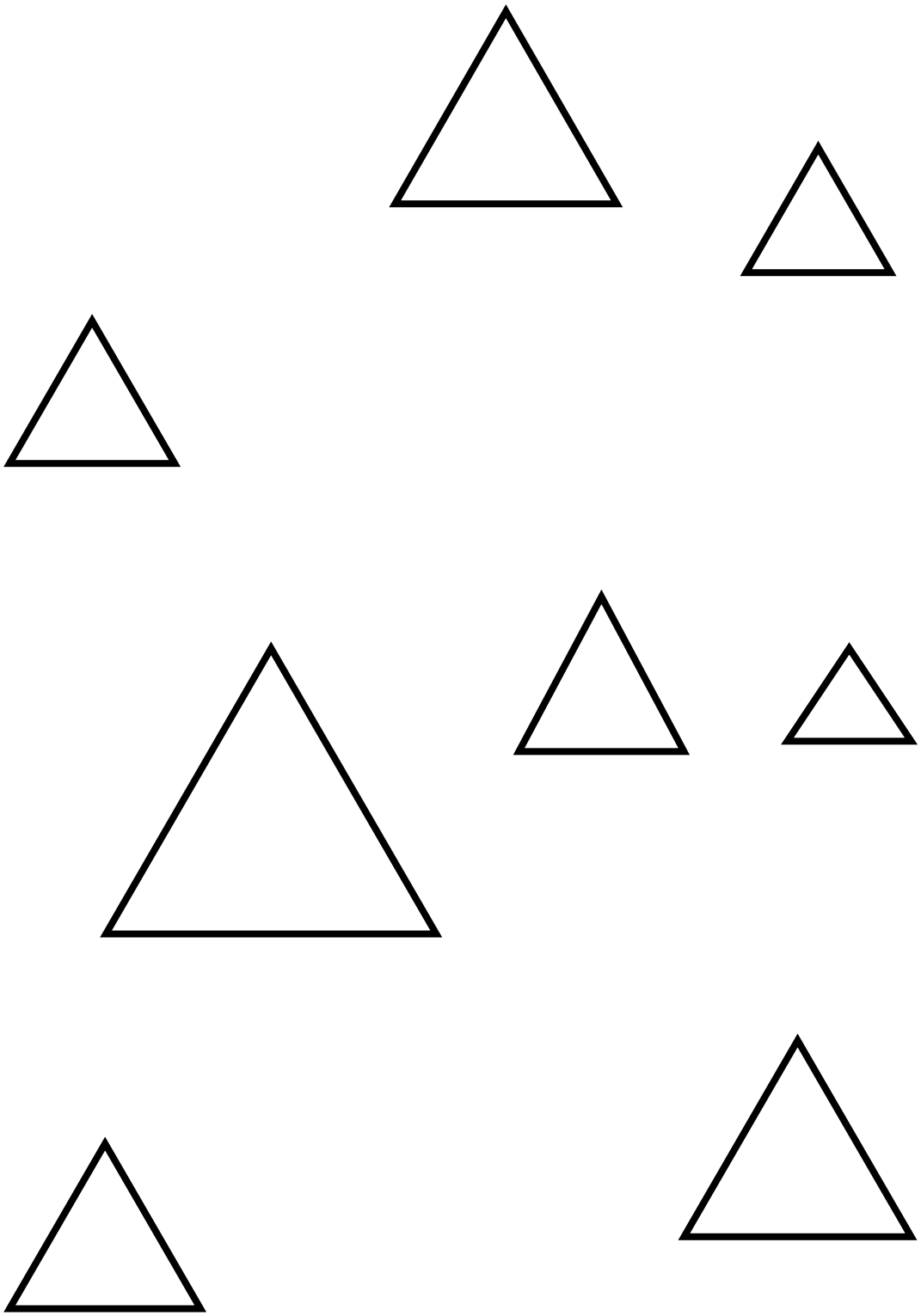

D) FINN DEN SOM ER **<u>NEDERST</u>** på arket

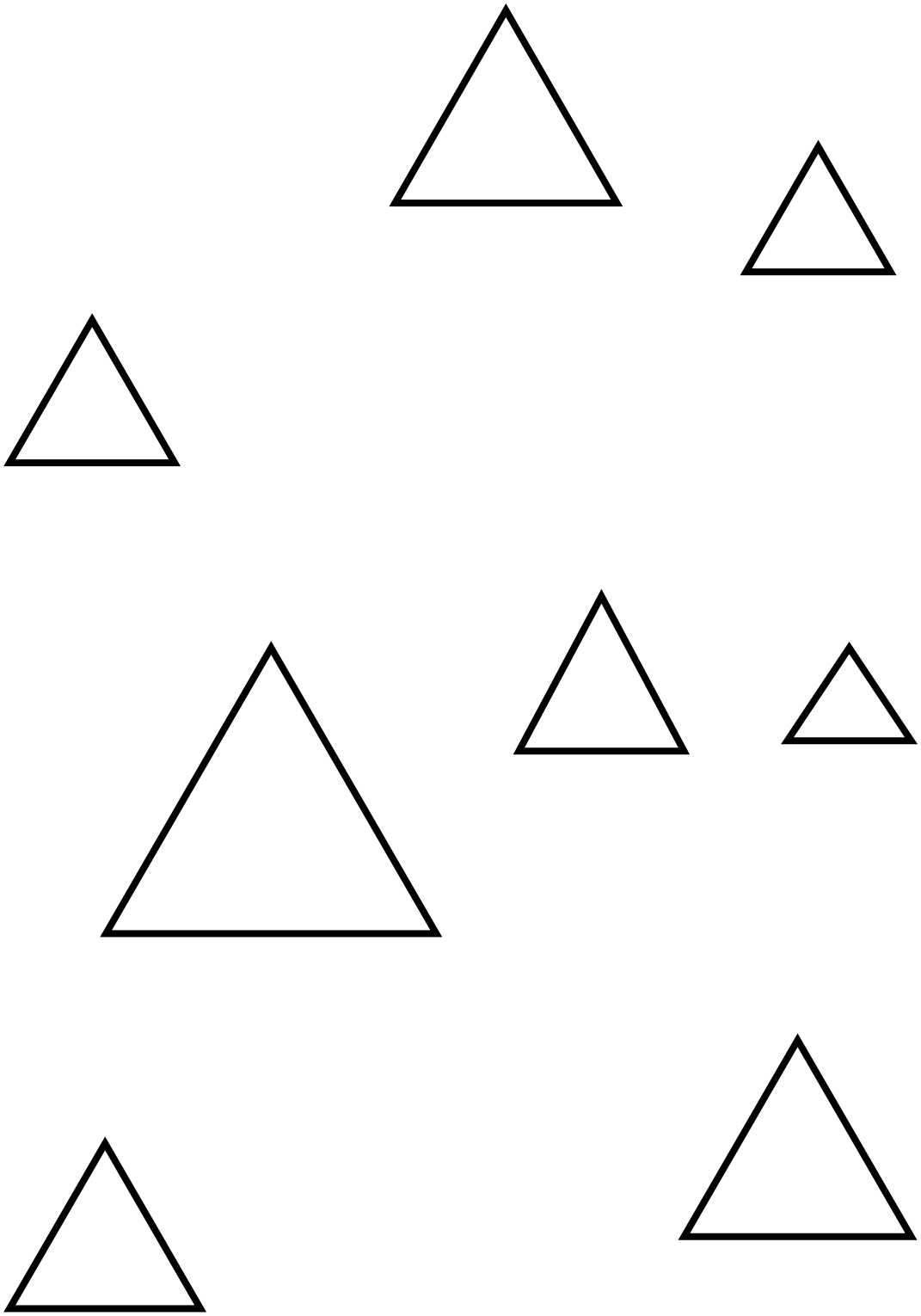

3

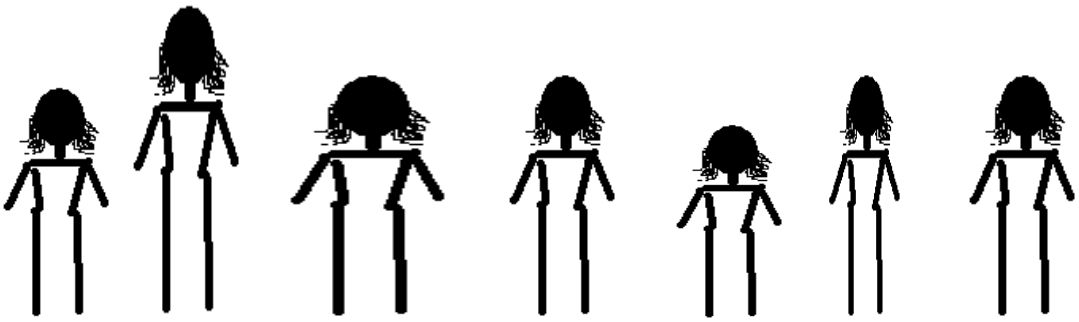

a) Finn personen som står **lengst til høyre**:

b)

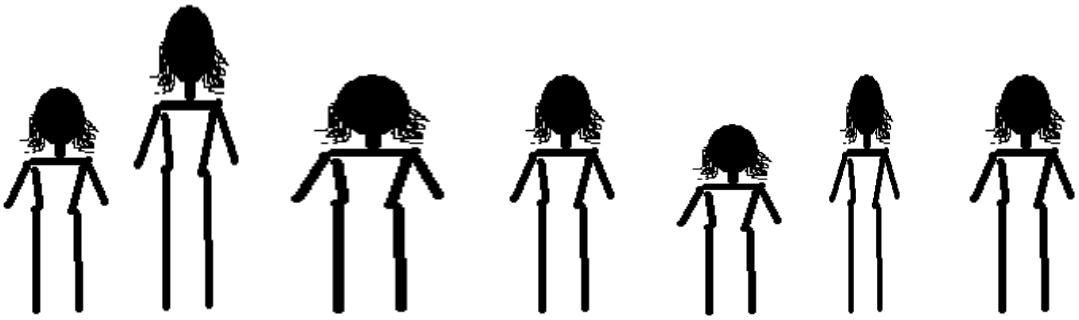

Finn personen som står **i midten**:

c)

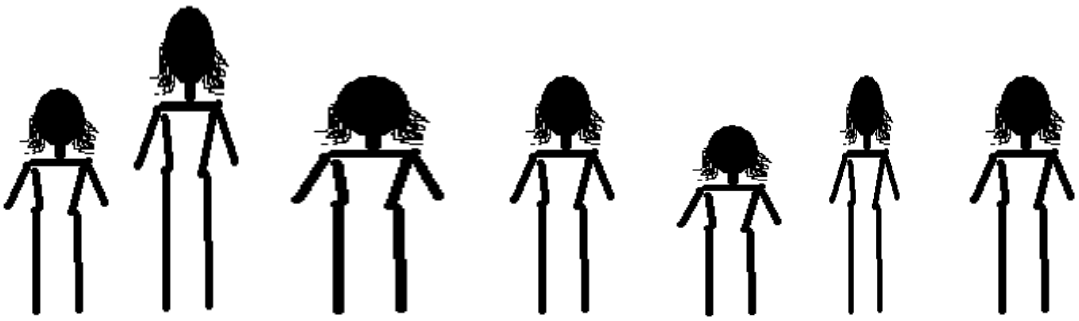

Finn personen som står **lengst til venstre**:

4

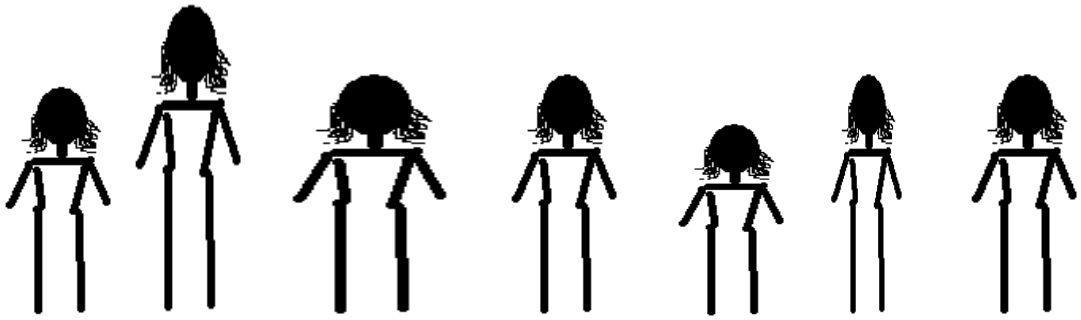

a) Finn den **høyeste** personen:

b)

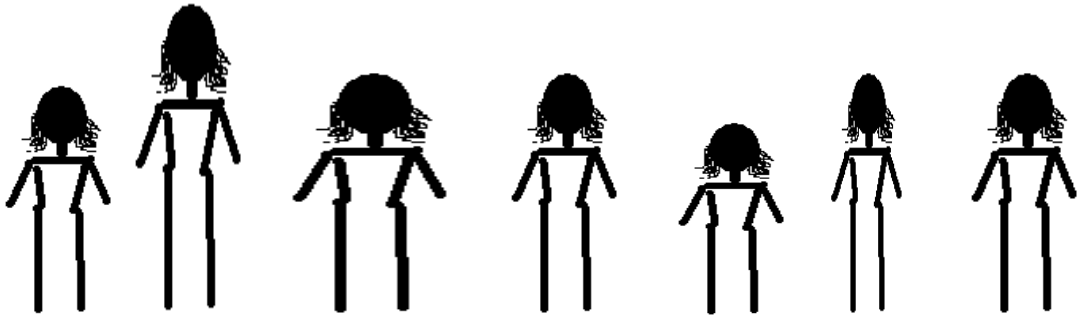

Finn den **laveste** personen:

c)

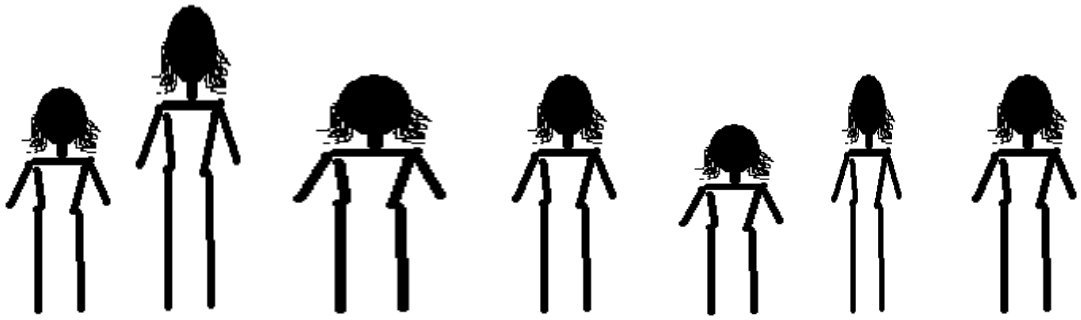

Finn den **tykkeste** personen:

5

a)

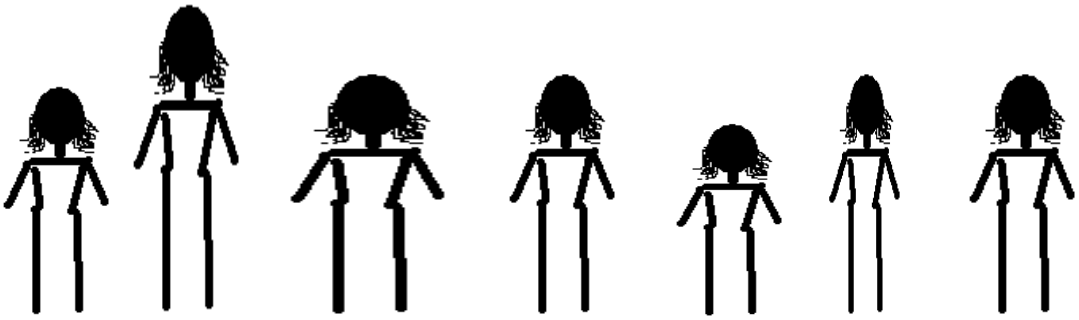

Finn person nr 2 fra høyre:

b)

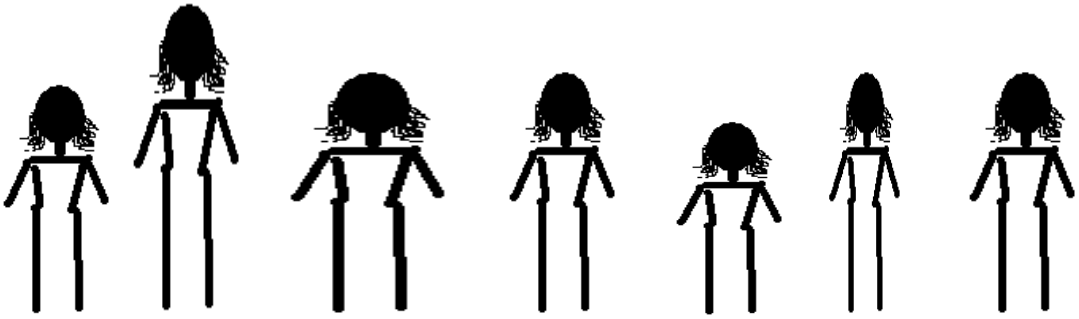

Finn person nr 3 fra venstre:

c)

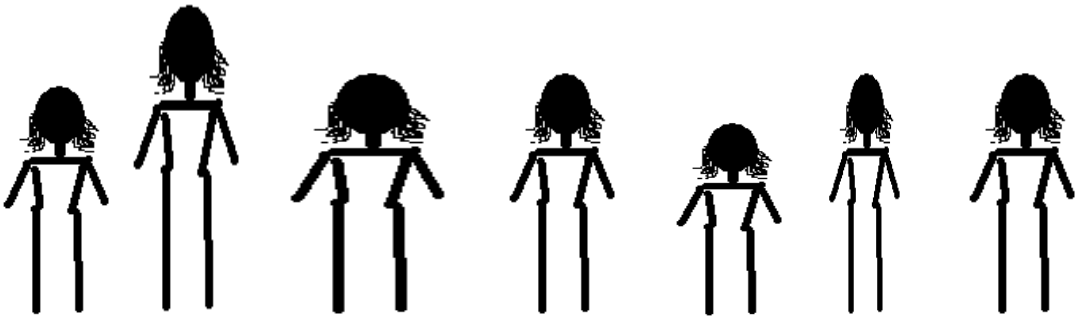

Finn personen som står til høyre for personen i midten: